Name: _____ Teacher: _____

Grade & Section: _____ Date: _____

9 Multiplication

Find the product of the numbers below. Write your answer in the space below each problem.

9 x 1

9 x 1 = _____

9 x 2

9 x 2 = _____

9 x 3

9 x 3 = _____

9 x 4

9 x 4 = _____

9 x 5

9 x 5 = _____

9 x 6

9 x 6 = _____

Name: _____ Date: _____

9 Matching Multiplication

Draw a line to match the problems to their answers below.

9 x 1 =	27
9 x 2 =	18
9 x 3 =	9
9 x 4 =	45
9 x 5 =	36

Name: _____ Date: _____

9 Matching Multiplication

Draw a line to match the problems to their answers below.

9 x 1 =	9 + 9
9 x 2 =	10 + 17
9 x 3 =	8 + 1
9 x 4 =	20 + 25
9 x 5 =	36 + 0

9

Name _____ Teacher _____

Class _____ Date _____

Time to do Multiplication !

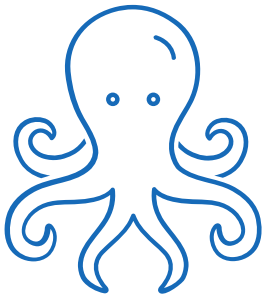

9 x1	9 x3	9 x3	9 x2
9 x5	9 x6	9 x7	9 x8
9 x9	9 x10	9 x11	9 x12
9 x13	9 x14	9 x15	9 x16

9 Multiplication with fun

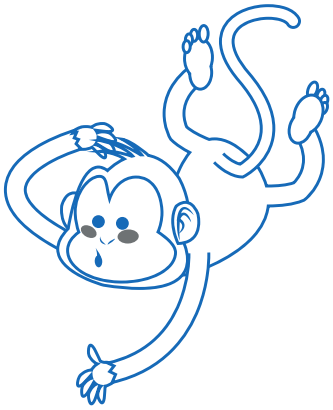

Student's Name _____ Year & Section _____

LET'S MAKE MULTIPLICATION FUN!

Solve the equations and write the correct answers in the bubbles.

9 x 1 =		9 x 2 =	
9 x 3 =		9 x 4 =	
9 x 5 =		9 x 6 =	
9 x 7 =		9 x 8 =	
9 x 9 =		9 x 10 =	
9 x 11 =		9 x 12 =	

9 Multiplication

Find the product of the numbers below

Name: **Date:**

Section: **Score:**

Solve the problems listed below and fill in the correct answer in the spaces provided.

1.

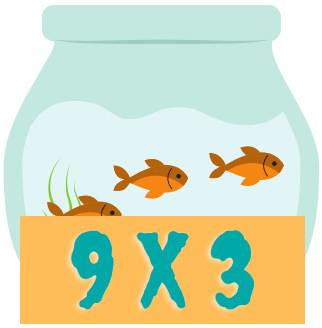

_____

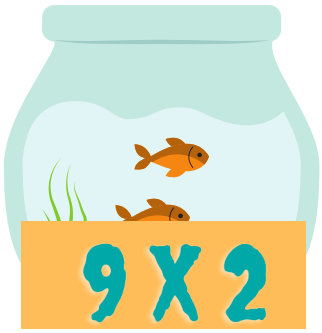

_____

2.

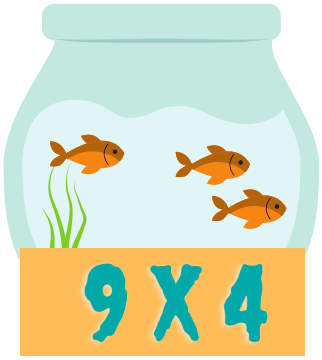

_____

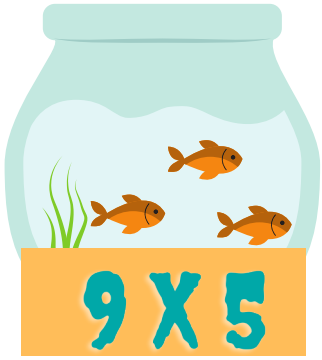

_____

3.

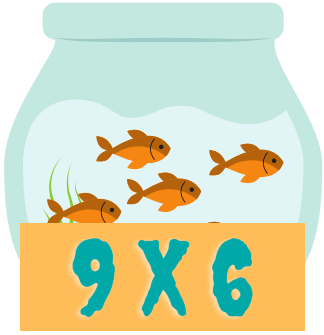

_____

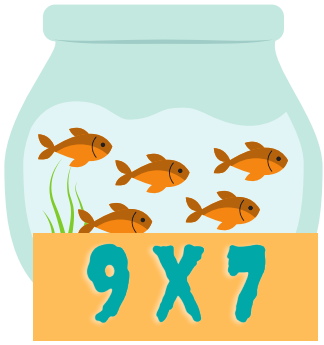

_____

9 MULTIPLICATION

HAVE FUN LEARNING HOW TO MULTIPLY

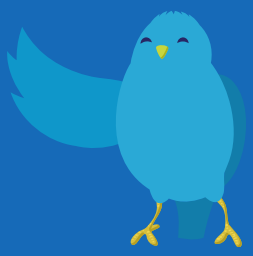

Name _____ Section _____

Date _____ Score _____

Instructions: Solve the equation and fill in the answer.

1.) 9 x 3 = ___

2.) 9 x 4 = ___

3.) 9 x 7 = ____

4.) 9 x 2 = ___

5.) 9 x 6 = ___

6.) 9 x 9 = ___

NAME

CLASS

DATE

SCORE

9 Multiplication

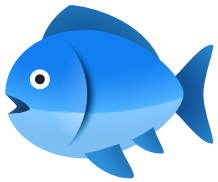

LET'S MULTIPLY

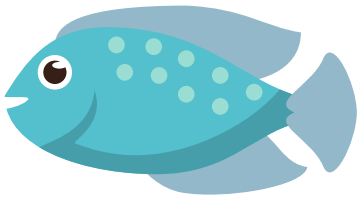

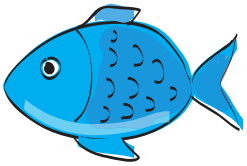

Solve the multiplication equations and write the correct answers in the circles.

9 x 3	◯	9 x 2	◯
9 x 5	◯	9 x 7	◯
9 x 8	◯	9 x 1	◯
9 x 1	◯	9 x 1	◯
9 x 3	◯	9 x 11	◯
9 x 7	◯	9 x 10	◯